To know how to use a number line to 1,000

1 Mark any two numbers on these number lines.

a

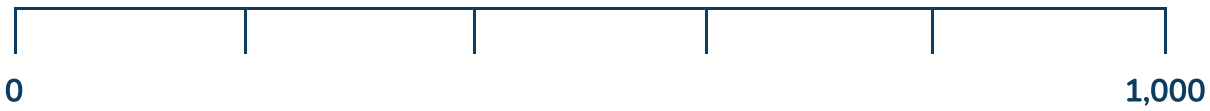

b

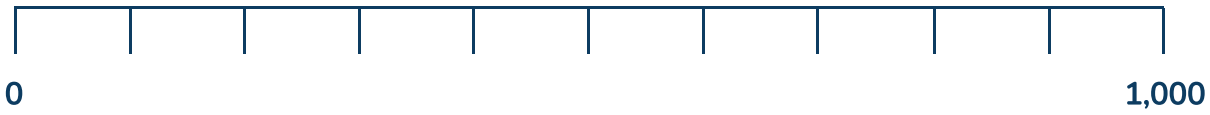

c

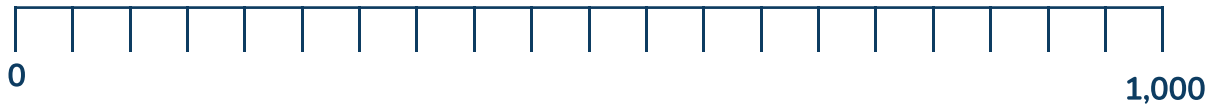

2

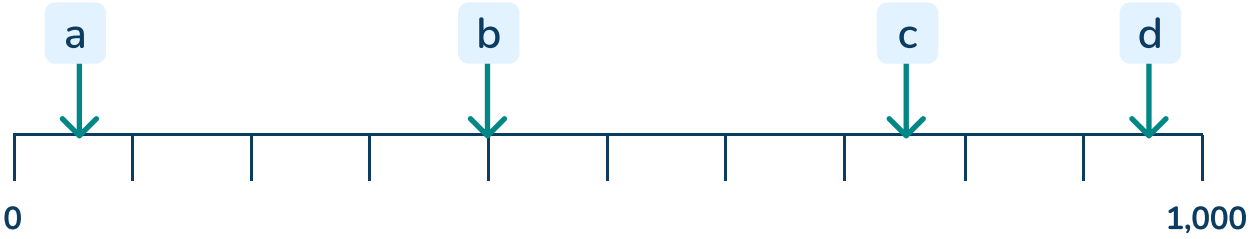

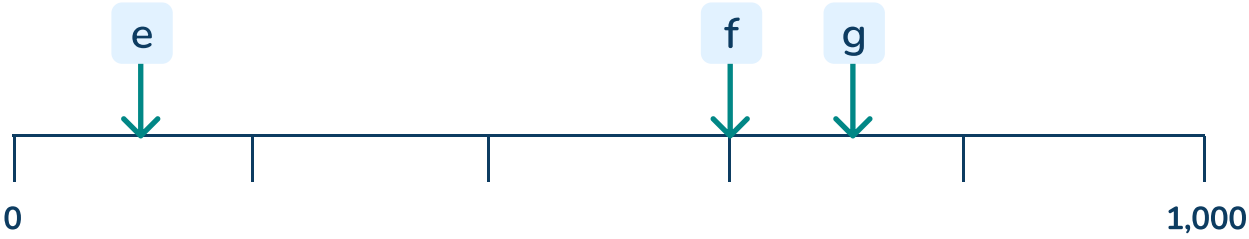

Identify the value of each arrow.

© Third Space Learning 2022. You may photocopy this page.

To know how to use a number line to 1,000

3 Mark any two numbers on these number lines.

a

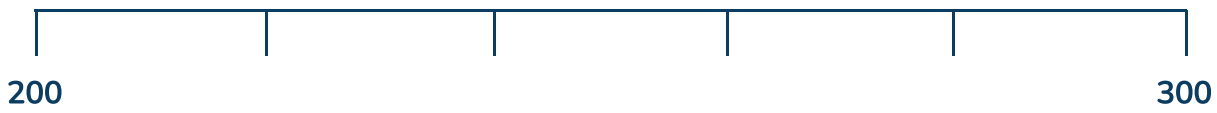

b

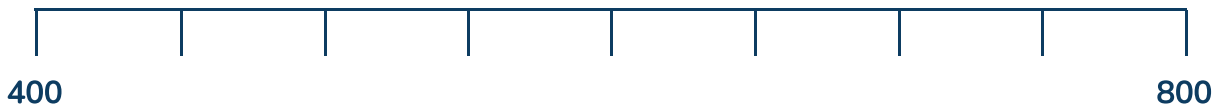

c

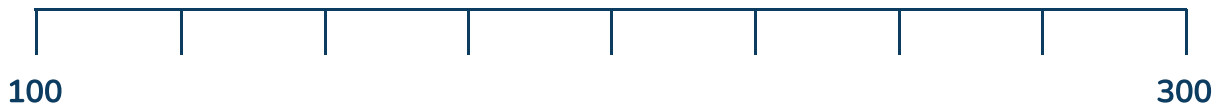

© Third Space Learning 2022. You may photocopy this page.

To know how to use a number line to 1,000

Question Number	Question	Answer
1	a to c) Mark any two numbers on these number lines.	a) 200, 400, 600, 800 b) 100, 200, 300, 400, 500, 600, 700, 800, 900 c) 50, 100, 150, 200, 250, 300, 350, 400, 450, 500, 550, 600, 650, 700, 750, 800, 850, 900, 950
2	a to g) Identify the value of each arrow.	a) 50 b) 400 c) 750 d) 950 e) 100 f) 600 g) 700
3	a to c) Mark any two numbers on these number lines.	a) 220, 240, 260, 280 b) 450, 500, 550, 600, 650, 700, 750 c) 125, 150, 175, 200, 225, 250, 275